WORKSHEET-19

CLASS 3

(SELF LEARNING)

Q1.

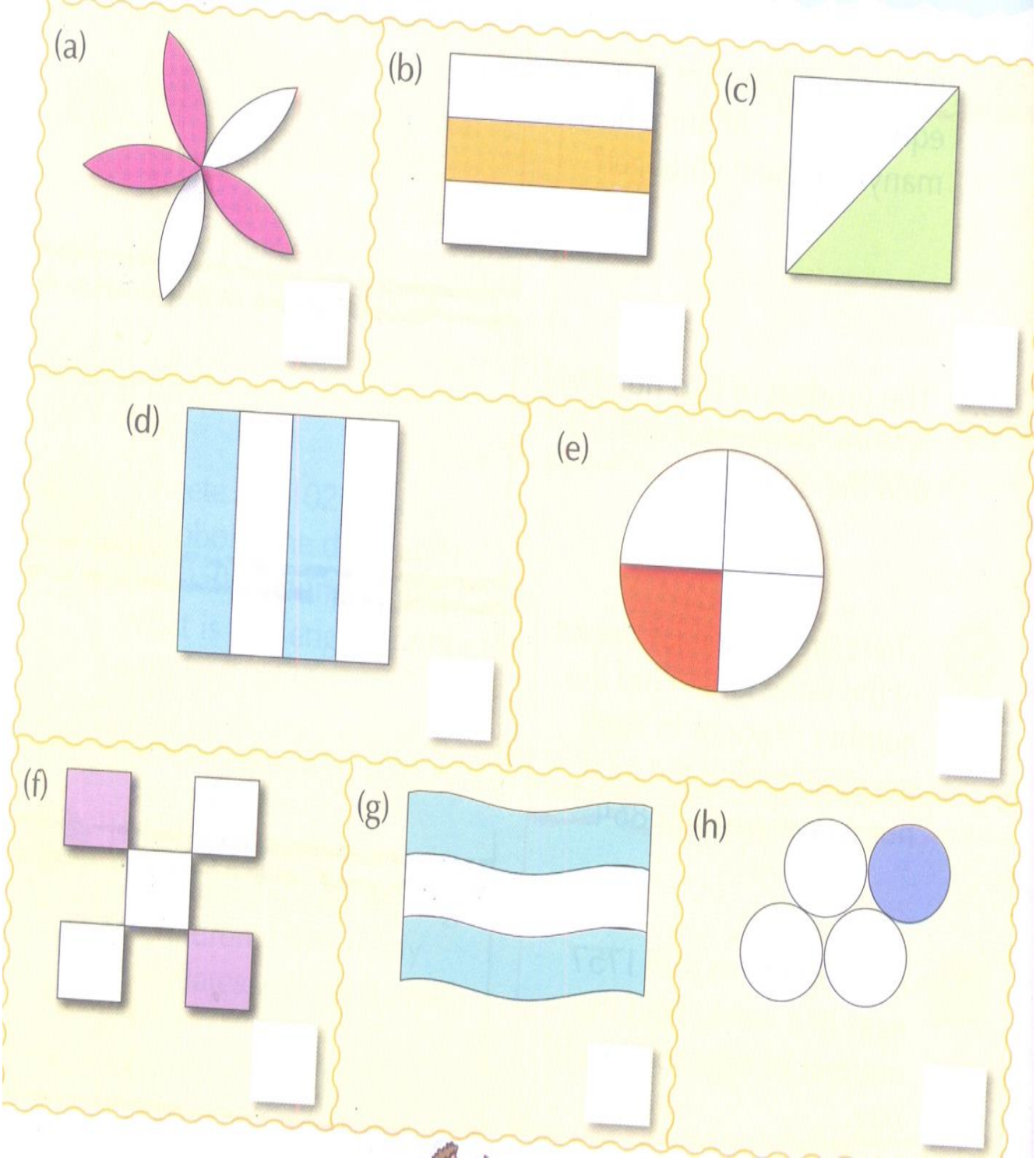

Write the fraction for the shaded portion:

Q2.Shade the shapes or as a part of collection as written in the box:

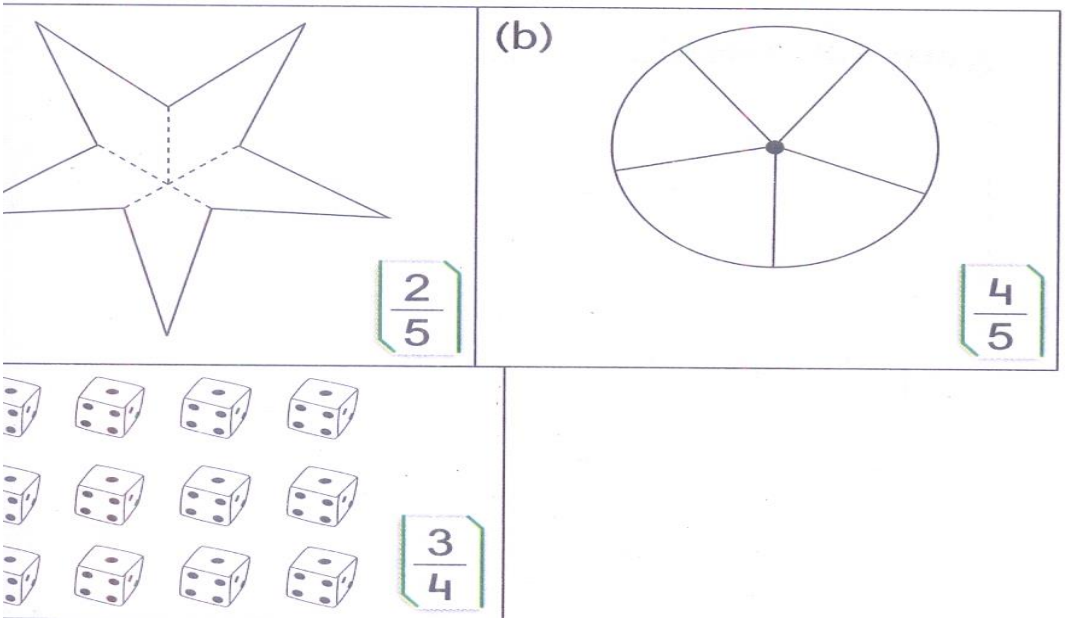

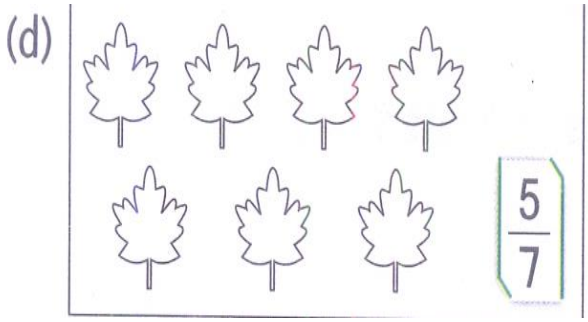

(e)

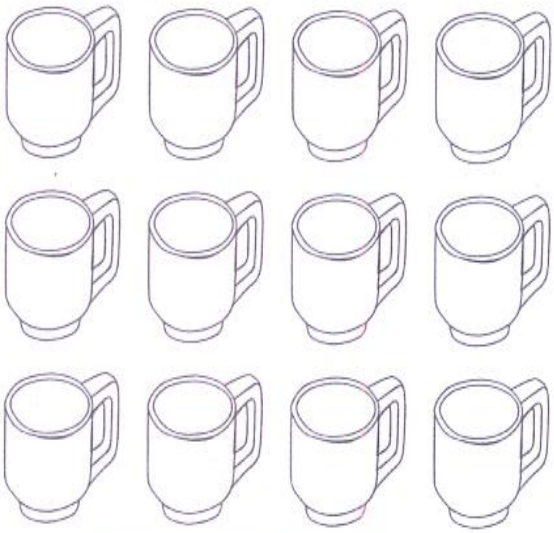

$\frac{1}{2}$

(f)

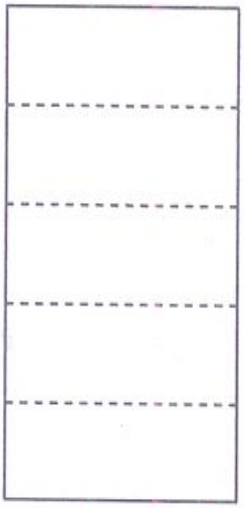

$\frac{1}{5}$

(g)

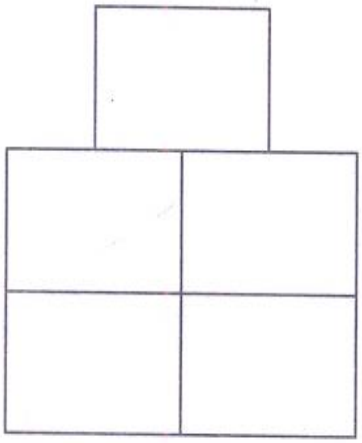

$\frac{3}{5}$