WORKSHEET-20

CLASS 3

(SELF LEARNING)

Q1.

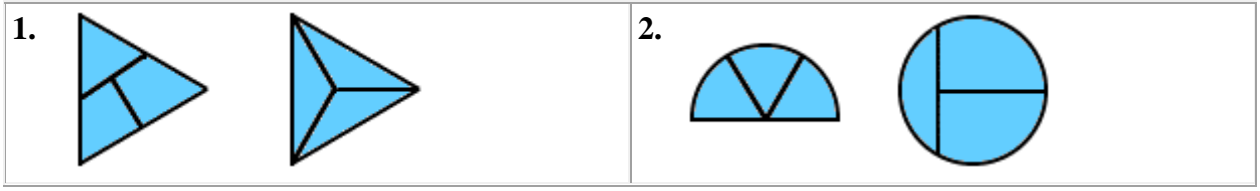

Circle the shape that shows three one - thirds.

Q2.

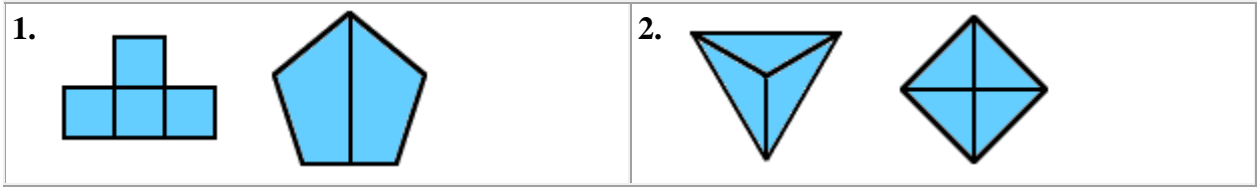

Circle the shape that shows four fourths.

Q3.

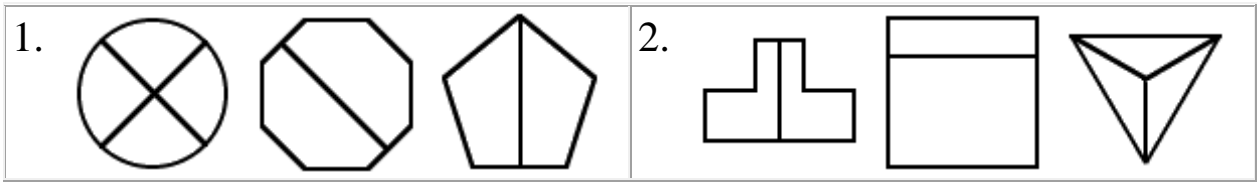

Find the shapes that show halves. Color $\frac{1}{2}$.

Q4.

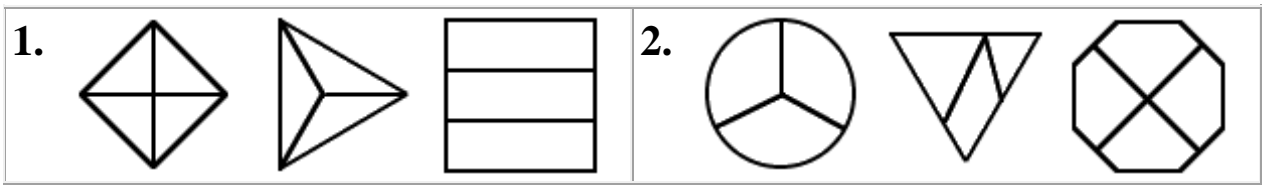

Find the shapes that show thirds. Color $\frac{1}{3}$.

Q5. Put a tick mark on the shape that shows two equal parts .

1. 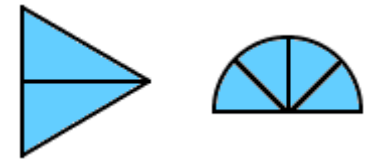	2. 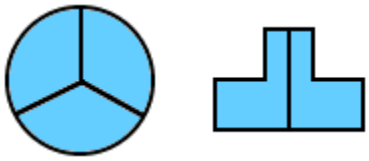
3. 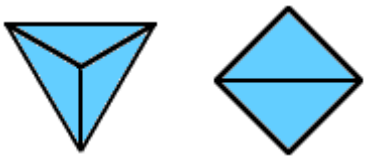	4. 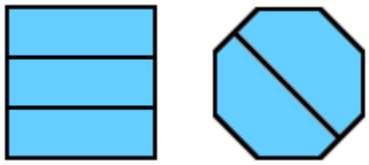
5. 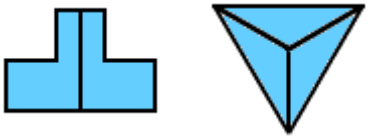	6. 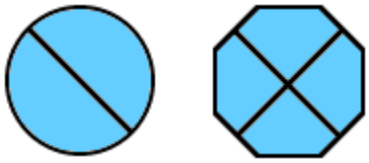
7. 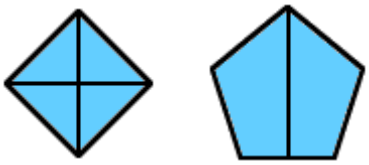	8. 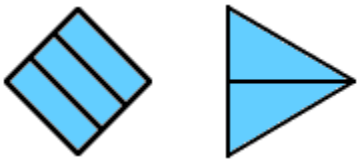
	9. 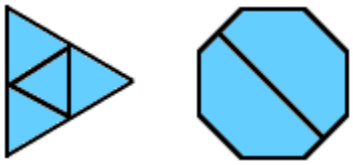
10. 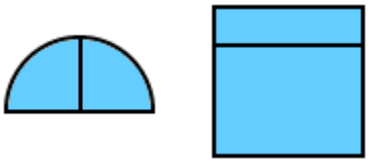	11. 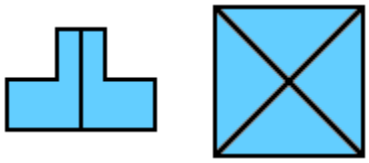
12. 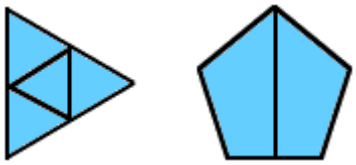	13. 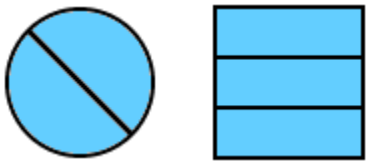